Name: Date: Wednesday, August 24, 2016

# MATH 181 F1 Worksheet: Euler Circuits

**Question 1: Do you think the following graphs have Euler circuits? If so label one.**

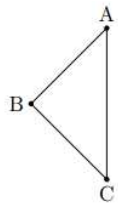


i

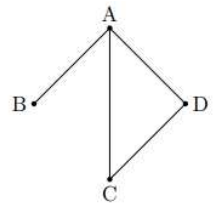


iii

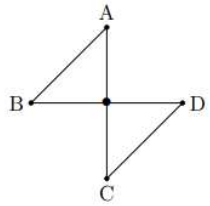


ii

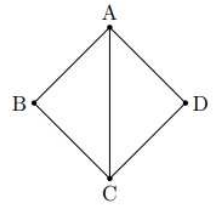


iv

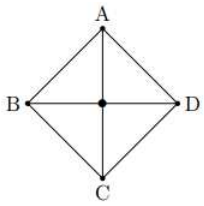


v

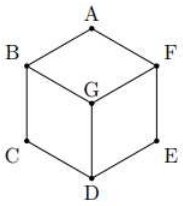


vii

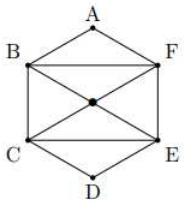


vi

**Question 2: What criteria are needed to force an Euler circuit?**

**Question 3: Add duplicate edges to Eulerize the graphs with no Euler circuit.**